1998

PHYSICS B

SECTION I

Time—90 minutes

70 Questions

Directions: Each of the questions or incomplete statements below is followed by five suggested answers or completions. Select the one that is best in each case and then fill in the corresponding oval on the answer sheet.

Note: To simplify calculations, you may use $g = 10\ \text{m/s}^2$ in all problems.

1. A solid metal ball and a hollow plastic ball of the same external radius are released from rest in a large vacuum chamber. When each has fallen 1 m, they both have the same

   (A) inertia
   (B) speed
   (C) momentum
   (D) kinetic energy
   (E) change in potential energy

2. A student weighing 700 N climbs at constant speed to the top of an 8 m vertical rope in 10 s. The average power expended by the student to overcome gravity is most nearly

   (A) 1.1 W
   (B) 87.5 W
   (C) 560 W
   (D) 875 W
   (E) 5,600 W

3. A railroad car of mass m is moving at speed v when it collides with a second railroad car of mass M which is at rest. The two cars lock together instantaneously and move along the track. What is the speed of the cars immediately after the collision?

   (A) $\frac{v}{2}$

   (B) $\frac{mv}{M}$

   (C) $\frac{Mv}{m}$

   (D) $\frac{(m+M)v}{m}$

   (E) $\frac{mv}{m+M}$

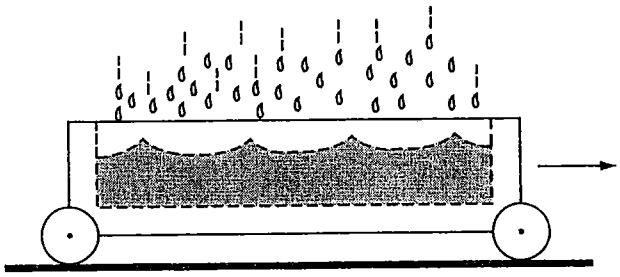

4. An open cart on a level surface is rolling without frictional loss through a vertical downpour of rain, as shown above. As the cart rolls, an appreciable amount of rainwater accumulates in the cart. The speed of the cart will

   (A) increase because of conservation of momentum
   (B) increase because of conservation of mechanical energy
   (C) decrease because of conservation of momentum
   (D) decrease because of conservation of mechanical energy
   (E) remain the same because the raindrops are falling perpendicular to the direction of the cart's motion

5. Units of power include which of the following?

   I. Watt
   II. Joule per second
   III. Kilowatt-hour

   (A) I only
   (B) III only
   (C) I and II only
   (D) II and III only
   (E) I, II, and III

GO ON TO THE NEXT PAGE

6. A 2 kg object moves in a circle of radius 4 m at a constant speed of 3 m/s. A net force of 4.5 N acts on the object. What is the angular momentum of the object with respect to an axis perpendicular to the circle and through its center?

(A) $9\frac{\text{N}\cdot\text{m}}{\text{kg}}$

(B) $12\frac{\text{m}^2}{\text{s}}$

(C) $13.5\frac{\text{kg}\cdot\text{m}^2}{\text{s}^2}$

(D) $18\frac{\text{N}\cdot\text{m}}{\text{kg}}$

(E) $24\frac{\text{kg}\cdot\text{m}^2}{\text{s}}$

7. Three forces act on an object. If the object is in translational equilibrium, which of the following must be true?

I. The vector sum of the three forces must equal zero.
II. The magnitudes of the three forces must be equal.
III. All three forces must be parallel.

(A) I only
(B) II only
(C) I and III only
(D) II and III only
(E) I, II, and III

GO ON TO THE NEXT PAGE

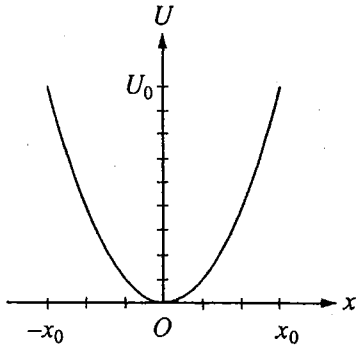

8. The graph above represents the potential energy U as a function of displacement x for an object on the end of a spring oscillating in simple harmonic motion with amplitude x_0. Which of the following graphs represents the kinetic energy K of the object as a function of displacement x ?

(A)

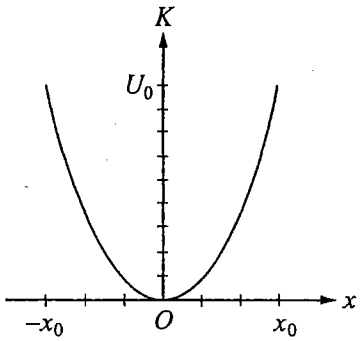

(B)

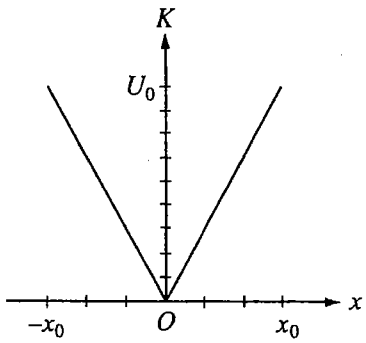

(C)

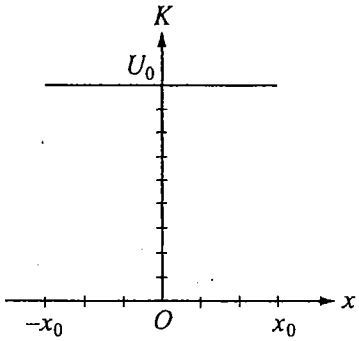

(D)

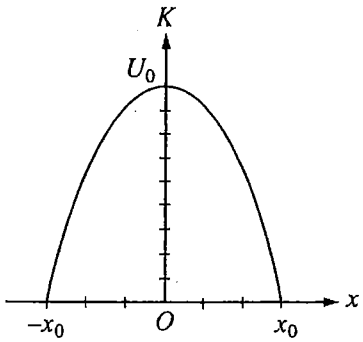

(E)

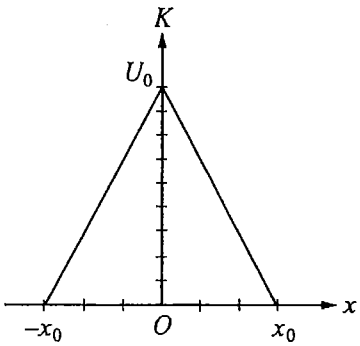

GO ON TO THE NEXT PAGE

9. A child pushes horizontally on a box of mass m which moves with constant speed v across a horizontal floor. The coefficient of friction between the box and the floor is μ. At what rate does the child do work on the box?

(A) μmgv
(B) mgv
(C) $v/\mu mg$
(D) $\mu mg/v$
(E) μmv^2

10. Quantum transitions that result in the characteristic sharp lines of the X-ray spectrum always involve

(A) the inner electron shells
(B) electron energy levels that have the same principal quantum number
(C) emission of beta particles from the nucleus
(D) neutrons within the nucleus
(E) protons within the nucleus

11. Which of the following experiments provided evidence that electrons exhibit wave properties?

I. Millikan oil-drop experiment
II. Davisson-Germer electron-diffraction experiment
III. J. J. Thomson's measurement of the charge-to-mass ratio of electrons

(A) I only
(B) II only
(C) I and III only
(D) II and III only
(E) I, II, and III

12. Quantities that are conserved in all nuclear reactions include which of the following?

I. Electric charge
II. Number of nuclei
III. Number of protons

(A) I only
(B) II only
(C) I and III only
(D) II and III only
(E) I, II, and III

13. Which of the following is true about the net force on an uncharged conducting sphere in a uniform electric field?

(A) It is zero.
(B) It is in the direction of the field.
(C) It is in the direction opposite to the field.
(D) It produces a torque on the sphere about the direction of the field.
(E) It causes the sphere to oscillate about an equilibrium position.

14. Two parallel conducting plates are connected to a constant voltage source. The magnitude of the electric field between the plates is 2,000 N/C. If the voltage is doubled and the distance between the plates is reduced to 1/5 the original distance, the magnitude of the new electric field is

(A) 800 N/C
(B) 1,600 N/C
(C) 2,400 N/C
(D) 5,000 N/C
(E) 20,000 N/C

GO ON TO THE NEXT PAGE

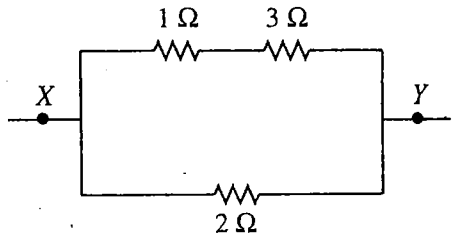

Questions 15-16 refer to the following diagram that shows part of a closed electrical circuit.

15. The electrical resistance of the part of the circuit shown between point X and point Y is

(A) $1\frac{1}{3}\ \Omega$

(B) $2\ \Omega$

(C) $2\frac{3}{4}\ \Omega$

(D) $4\ \Omega$

(E) $6\ \Omega$

16. When there is a steady current in the circuit, the amount of charge passing a point per unit of time is

(A) the same everywhere in the circuit
(B) greater at point X than at point Y
(C) greater in the 1 Ω resistor than in the 2 Ω resistor
(D) greater in the 1 Ω resistor than in the 3 Ω resistor
(E) greater in the 2 Ω resistor than in the 3 Ω resistor

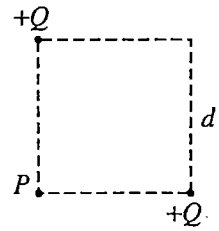

Questions 17-18

The figure above shows two particles, each with a charge of $+Q$, that are located at the opposite corners of a square of side d.

17. What is the direction of the net electric field at point P ?

(A) ↖

(B) ↗

(C) ↙

(D) ↘

(E) ↓

18. What is the potential energy of a particle of charge $+q$ that is held at point P ?

(A) Zero

(B) $\frac{\sqrt{2}}{4\pi\epsilon_0}\frac{qQ}{d}$

(C) $\frac{1}{4\pi\epsilon_0}\frac{qQ}{d}$

(D) $\frac{2}{4\pi\epsilon_0}\frac{qQ}{d}$

(E) $\frac{2\sqrt{2}}{4\pi\epsilon_0}\frac{qQ}{d}$

GO ON TO THE NEXT PAGE

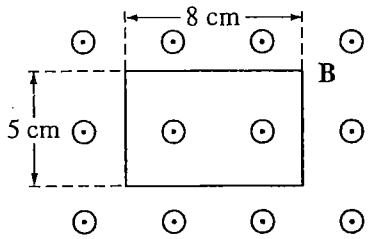

19. A rectangular wire loop is at rest in a uniform magnetic field **B** of magnitude 2 T that is directed out of the page. The loop measures 5 cm by 8 cm, and the plane of the loop is perpendicular to the field, as shown above. The total magnetic flux through the loop is

(A) zero
(B) 2×10^{-3} T·m^2
(C) 8×10^{-3} T·m^2
(D) 2×10^{-1} T·m^2
(E) 8×10^{-1} T·m^2

20. A certain coffeepot draws 4.0 A of current when it is operated on 120 V household lines. If electrical energy costs 10 cents per kilowatt-hour, how much does it cost to operate the coffeepot for 2 hours?

(A) 2.4 cents
(B) 4.8 cents
(C) 8.0 cents
(D) 9.6 cents
(E) 16 cents

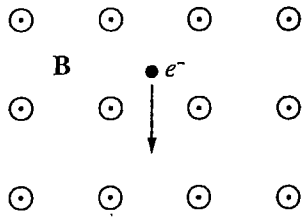

21. An electron is in a uniform magnetic field **B** that is directed out of the plane of the page, as shown above. When the electron is moving in the plane of the page in the direction indicated by the arrow, the force on the electron is directed

(A) toward the right
(B) out of the page
(C) into the page
(D) toward the top of the page
(E) toward the bottom of the page

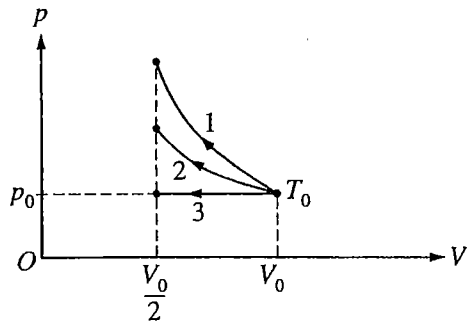

Questions 22-23

A certain quantity of an ideal gas initially at temperature T_0, pressure p_0, and volume V_0 is compressed to one-half its initial volume. As shown above, the process may be adiabatic (process 1), isothermal (process 2), or isobaric (process 3).

22. Which of the following is true of the mechanical work done on the gas?

(A) It is greatest for process 1.
(B) It is greatest for process 3.
(C) It is the same for processes 1 and 2 and less for process 3.
(D) It is the same for processes 2 and 3 and less for process 1.
(E) It is the same for all three processes.

23. Which of the following is true of the final temperature of this gas?

(A) It is greatest for process 1.
(B) It is greatest for process 2.
(C) It is greatest for process 3.
(D) It is the same for processes 1 and 2.
(E) It is the same for processes 1 and 3.

GO ON TO THE NEXT PAGE

24. In a certain process, 400 J of heat is added to a system and the system simultaneously does 100 J of work. The change in internal energy of the system is

(A) 500 J
(B) 400 J
(C) 300 J
(D) −100 J
(E) −300 J

25. An ice cube of mass m and specific heat c_i is initially at temperature T_1, where $T_1 < 273$ K. If L is the latent heat of fusion of water, and the specific heat of water is c_w, how much energy is required to convert the ice cube to water at temperature T_2, where $273 \text{ K} < T_2 < 373$ K?

(A) $m[c_i(273 - T_1) + L + c_w(373 - T_2)]$

(B) $m[c_i(273 - T_1) + L + c_w(T_2 - 273)]$

(C) $c_i(273 - T_1) + c_w(T_2 - 273)$

(D) $mL + c_w(T_2 - T_1)$

(E) $mL + \left(\frac{c_w + c_i}{2}\right)(T_2 - T_1)$

26. A concave mirror with a radius of curvature of 1.0 m is used to collect light from a distant star. The distance between the mirror and the image of the star is most nearly

(A) 0.25 m
(B) 0.50 m
(C) 0.75 m
(D) 1.0 m
(E) 2.0 m

27. When light passes from air into water, the frequency of the light remains the same. What happens to the speed and the wavelength of light as it crosses the boundary in going from air into water?

	Speed	Wavelength
(A)	Increases	Remains the same
(B)	Remains the same	Decreases
(C)	Remains the same	Remains the same
(D)	Decreases	Increases
(E)	Decreases	Decreases

28. A physics student places an object 6.0 cm from a converging lens of focal length 9.0 cm. What is the magnitude of the magnification of the image produced?

(A) 0.6
(B) 1.5
(C) 2.0
(D) 3.0
(E) 3.6

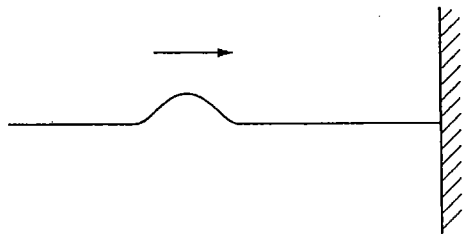

29. One end of a horizontal string is fixed to a wall. A transverse wave pulse is generated at the other end, moves toward the wall as shown above, and is reflected at the wall. Properties of the reflected pulse include which of the following?

I. It has a greater speed than that of the incident pulse.
II. It has a greater amplitude than that of the incident pulse.
III. It is on the opposite side of the string from the incident pulse.

(A) I only
(B) III only
(C) I and II only
(D) II and III only
(E) I, II, and III

GO ON TO THE NEXT PAGE

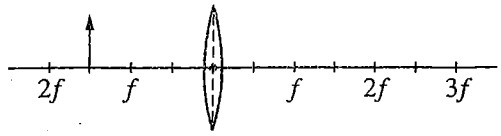

30. An object is placed at a distance of $1.5f$ from a converging lens of focal length f, as shown above. What type of image is formed and what is its size relative to the object?

	Type	Size
(A)	Virtual	Larger
(B)	Virtual	Same size
(C)	Virtual	Smaller
(D)	Real	Larger
(E)	Real	Smaller

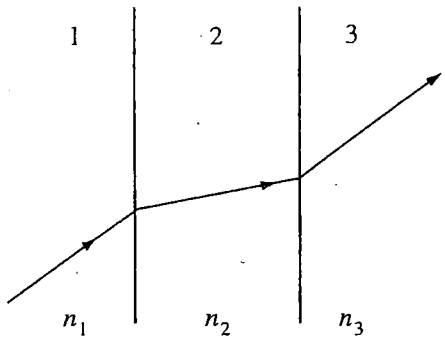

31. A light ray passes through substances 1, 2, and 3, as shown above. The indices of refraction for these three substances are n_1, n_2, and n_3, respectively. Ray segments in 1 and in 3 are parallel. From the directions of the ray, one can conclude that

(A) n_3 must be the same as n_1
(B) n_2 must be less than n_1
(C) n_2 must be less than n_3
(D) n_1 must be equal to 1.00
(E) all three indices must be the same

32. At noon a radioactive sample decays at a rate of 4,000 counts per minute. At 12:30 P.M. the decay rate has decreased to 2,000 counts per minute. The predicted decay rate at 1:30 P.M. is

(A) 0 counts per minute
(B) 500 counts per minute
(C) 667 counts per minute
(D) 1,000 counts per minute
(E) 1,333 counts per minute

33. A negative beta particle and a gamma ray are emitted during the radioactive decay of a nucleus of $^{214}_{82}Pb$. Which of the following is the resulting nucleus?

(A) $^{210}_{80}Hg$

(B) $^{214}_{81}Tl$

(C) $^{213}_{83}Bi$

(D) $^{214}_{83}Bi$

(E) $^{218}_{84}Po$

34. If the momentum of an electron doubles, its de Broglie wavelength is multiplied by a factor of

(A) $\frac{1}{4}$

(B) $\frac{1}{2}$

(C) 1

(D) 2

(E) 4

35. Quantum concepts are critical in explaining all of the following EXCEPT

(A) Rutherford's scattering experiments
(B) Bohr's theory of the hydrogen atom
(C) Compton scattering
(D) the blackbody spectrum
(E) the photoelectric effect

GO ON TO THE NEXT PAGE

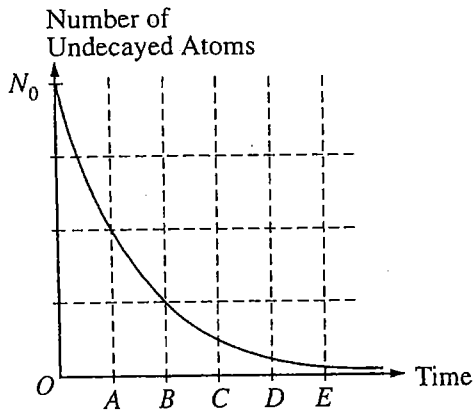

36. The graph above shows the decay of a sample of carbon 14 that initially contained N_0 atoms. Which of the lettered points on the time axis could represent the half-life of carbon 14 ?

(A) A
(B) B
(C) C
(D) D
(E) E

37. If photons of light of frequency f have momentum p, photons of light of frequency $2f$ will have a momentum of

(A) $2p$

(B) $\sqrt{2}p$

(C) p

(D) $\frac{p}{\sqrt{2}}$

(E) $\frac{1}{2}p$

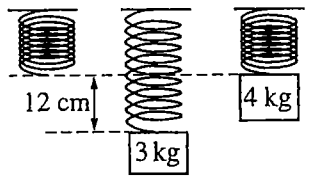

38. A block of mass 3.0 kg is hung from a spring, causing it to stretch 12 cm at equilibrium, as shown above. The 3.0 kg block is then replaced by a 4.0 kg block, and the new block is released from the position shown above, at which the spring is unstretched. How far will the 4.0 kg block fall before its direction is reversed?

(A) 9 cm
(B) 18 cm
(C) 24 cm
(D) 32 cm
(E) 48 cm

39. An object has a weight W when it is on the surface of a planet of radius R. What will be the gravitational force on the object after it has been moved to a distance of $4R$ from the center of the planet?

(A) $16W$

(B) $4W$

(C) W

(D) $\frac{1}{4}W$

(E) $\frac{1}{16}W$

40. What is the kinetic energy of a satellite of mass m that orbits the Earth, of mass M, in a circular orbit of radius R ?

(A) Zero

(B) $\frac{1}{2}\frac{GMm}{R}$

(C) $\frac{1}{4}\frac{GMm}{R}$

(D) $\frac{1}{2}\frac{GMm}{R^2}$

(E) $\frac{GMm}{R^2}$

GO ON TO THE NEXT PAGE

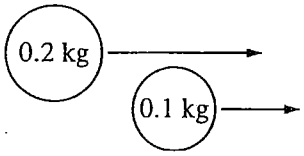

41. Two objects of mass 0.2 kg and 0.1 kg, respectively, move parallel to the x-axis, as shown above. The 0.2 kg object overtakes and collides with the 0.1 kg object. Immediately after the collision, the y-component of the velocity of the 0.2 kg object is 1 m/s upward. What is the y-component of the velocity of the 0.1 kg object immediately after the collision?

(A) 2 m/s downward
(B) 0.5 m/s downward
(C) 0 m/s
(D) 0.5 m/s upward
(E) 2 m/s upward

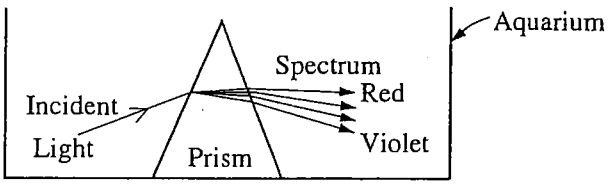

42. A beam of white light is incident on a triangular glass prism with an index of refraction of about 1.5 for visible light, producing a spectrum. Initially, the prism is in a glass aquarium filled with air, as shown above. If the aquarium is filled with water with an index of refraction of 1.3, which of the following is true?

(A) No spectrum is produced.
(B) A spectrum is produced, but the deviation of the beam is opposite to that in air.
(C) The positions of red and violet are reversed in the spectrum.
(D) The spectrum produced has greater separation between red and violet than that produced in air.
(E) The spectrum produced has less separation between red and violet than that produced in air.

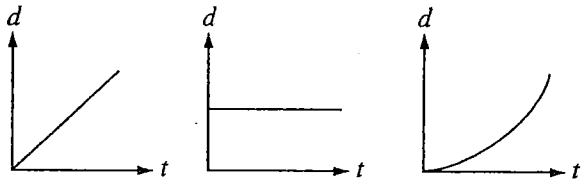

Questions 43-44

Three objects can only move along a straight, level path. The graphs below show the position d of each of the objects plotted as a function of time t.

I II III

43. The magnitude of the momentum of the object is increasing in which of the cases?

(A) II only
(B) III only
(C) I and II only
(D) I and III only
(E) I, II, and III

44. The sum of the forces on the object is zero in which of the cases?

(A) II only
(B) III only
(C) I and II only
(D) I and III only
(E) I, II, and III

GO ON TO THE NEXT PAGE

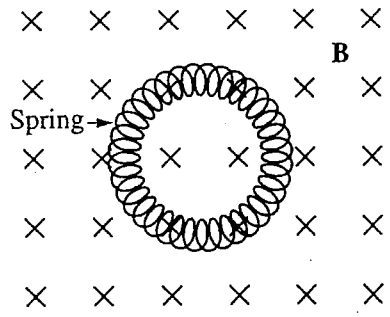

45. A metal spring has its ends attached so that it forms a circle. It is placed in a uniform magnetic field, as shown above. Which of the following will NOT cause a current to be induced in the spring?

(A) Changing the magnitude of the magnetic field
(B) Increasing the diameter of the circle by stretching the spring
(C) Rotating the spring about a diameter
(D) Moving the spring parallel to the magnetic field
(E) Moving the spring in and out of the magnetic field

Questions 46-47

A magnetic field of 0.1 T forces a proton beam of 1.5 mA to move in a circle of radius 0.1 m. The plane of the circle is perpendicular to the magnetic field.

46. Of the following, which is the best estimate of the work done by the magnetic field on the protons during one complete orbit of the circle?

(A) 0 J
(B) 10^{-22} J
(C) 10^{-5} J
(D) 10^{2} J
(E) 10^{20} J

47. Of the following, which is the best estimate of the speed of a proton in the beam as it moves in the circle?

(A) 10^{-2} m/s
(B) 10^{3} m/s
(C) 10^{6} m/s
(D) 10^{8} m/s
(E) 10^{15} m/s

GO ON TO THE NEXT PAGE

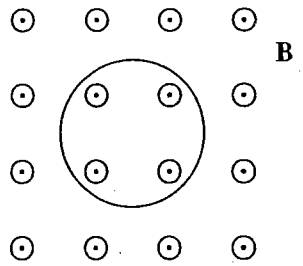

48. A single circular loop of wire in the plane of the page is perpendicular to a uniform magnetic field **B** directed out of the page, as shown above. If the magnitude of the magnetic field is decreasing, then the induced current in the wire is

(A) directed upward out of the paper
(B) directed downward into the paper
(C) clockwise around the loop
(D) counterclockwise around the loop
(E) zero (no current is induced)

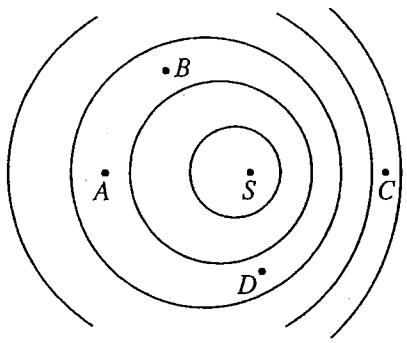

49. A small vibrating object on the surface of a ripple tank is the source of waves of frequency 20 Hz and speed 60 cm/s. If the source S is moving to the right, as shown above, with speed 20 cm/s, at which of the labeled points will the frequency measured by a stationary observer be greatest?

(A) A
(B) B
(C) C
(D) D
(E) It will be the same at all four points.

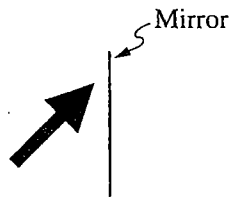

50. An object, slanted at an angle of 45°, is placed in front of a vertical plane mirror, as shown above. Which of the following shows the apparent position and orientation of the object's image?

(A)
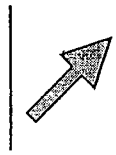

(B)
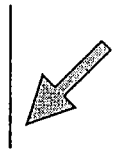

(C)
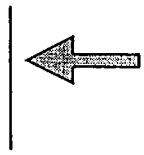

(D)
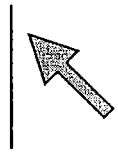

(E)
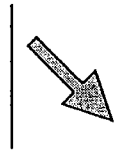

GO ON TO THE NEXT PAGE

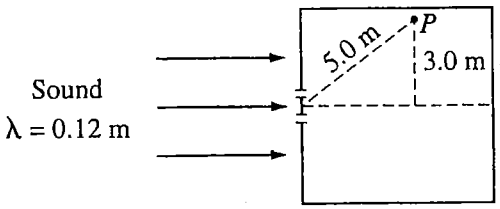

51. Plane sound waves of wavelength 0.12 m are incident on two narrow slits in a box with nonreflecting walls, as shown above. At a distance of 5.0 m from the center of the slits, a first-order maximum occurs at point P, which is 3.0 m from the central maximum. The distance between the slits is most nearly

(A) 0.07 m
(B) 0.09 m
(C) 0.16 m
(D) 0.20 m
(E) 0.24 m

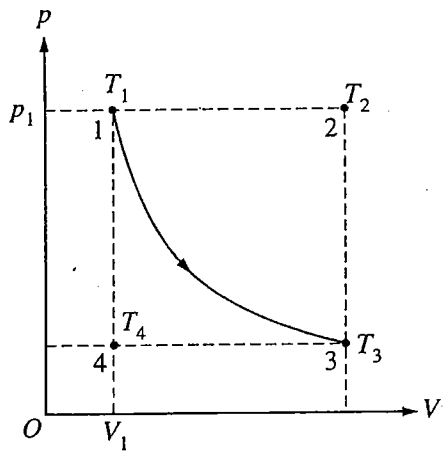

52. An ideal gas is initially in a state that corresponds to point 1 on the graph above, where it has pressure p_1, volume V_1, and temperature T_1. The gas undergoes an isothermal process represented by the curve shown, which takes it to a final state 3 at temperature T_3. If T_2 and T_4 are the temperatures the gas would have at points 2 and 4, respectively, which of the following relationships is true?

(A) $T_1 < T_3$
(B) $T_1 < T_2$
(C) $T_1 < T_4$
(D) $T_1 = T_2$
(E) $T_1 = T_4$

53. The absolute temperature of a sample of monatomic ideal gas is doubled at constant volume. What effect, if any, does this have on the pressure and density of the sample of gas?

	Pressure	Density
(A)	Remains the same	Remains the same
(B)	Remains the same	Doubles
(C)	Doubles	Remains the same
(D)	Doubles	Is multiplied by a factor of 4
(E)	Is multiplied by a factor of 4	Doubles

54. The disk-shaped head of a pin is 1.0 mm in diameter. Which of the following is the best estimate of the number of atoms in the layer of atoms on the top surface of the pinhead?

(A) 10^4
(B) 10^{14}
(C) 10^{24}
(D) 10^{34}
(E) 10^{50}

55. In an experiment, light of a particular wavelength is incident on a metal surface, and electrons are emitted from the surface as a result. To produce more electrons per unit time but with less kinetic energy per electron, the experimenter should do which of the following?

(A) Increase the intensity and decrease the wavelength of the light.
(B) Increase the intensity and the wavelength of the light.
(C) Decrease the intensity and the wavelength of the light.
(D) Decrease the intensity and increase the wavelength of the light.
(E) None of the above would produce the desired result.

GO ON TO THE NEXT PAGE

56. An object moves up and down the y-axis with an acceleration given as a function of time t by the expression $a = A \sin \omega t$, where A and ω are constants. What is the period of this motion?

(A) ω

(B) $2\pi\omega$

(C) $\omega^2 A$

(D) $\frac{2\pi}{\omega}$

(E) $\frac{\omega}{2\pi}$

57. A ball of mass 0.4 kg is initially at rest on the ground. It is kicked and leaves the kicker's foot with a speed of 5.0 m/s in a direction 60° above the horizontal. The magnitude of the impulse imparted by the ball to the foot is most nearly

(A) 1 N·s

(B) $\sqrt{3}$ N·s

(C) 2 N·s

(D) $\frac{2}{\sqrt{3}}$ N·s

(E) 4 N·s

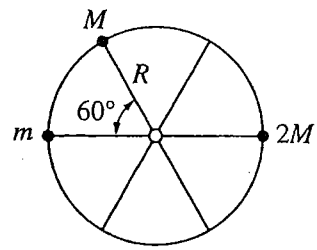

58. A wheel of radius R and negligible mass is mounted on a horizontal frictionless axle so that the wheel is in a vertical plane. Three small objects having masses m, M, and $2M$, respectively, are mounted on the rim of the wheel, as shown above. If the system is in static equilibrium, what is the value of m in terms of M ?

(A) $\frac{M}{2}$

(B) M

(C) $\frac{3M}{2}$

(D) $2M$

(E) $\frac{5M}{2}$

GO ON TO THE NEXT PAGE

Questions 59-60

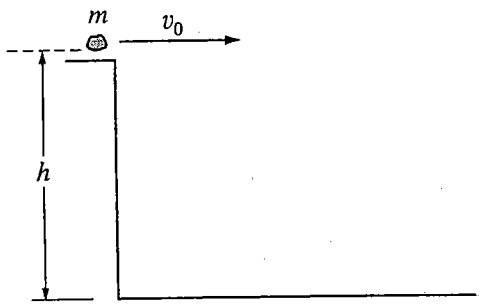

A rock of mass m is thrown horizontally off a building from a height h, as shown above. The speed of the rock as it leaves the thrower's hand at the edge of the building is v_0.

59. How much time does it take the rock to travel from the edge of the building to the ground?

(A) $\sqrt{hv_0}$
(B) h/v_0
(C) hv_0/g
(D) $2h/g$
(E) $\sqrt{2h/g}$

60. What is the kinetic energy of the rock just before it hits the ground?

(A) mgh
(B) $\frac{1}{2}mv_0^2$
(C) $\frac{1}{2}mv_0^2 - mgh$
(D) $\frac{1}{2}mv_0^2 + mgh$
(E) $mgh - \frac{1}{2}mv_0^2$

61. Which of the following statements is NOT a correct assumption of the classical model of an ideal gas?

(A) The molecules are in random motion.
(B) The volume of the molecules is negligible compared with the volume occupied by the gas.
(C) The molecules obey Newton's laws of motion.
(D) The collisions between molecules are inelastic.
(E) The only appreciable forces on the molecules are those that occur during collisions.

62. A sample of an ideal gas is in a tank of constant volume. The sample absorbs heat energy so that its temperature changes from 300 K to 600 K. If v_1 is the average speed of the gas molecules before the absorption of heat and v_2 is their average speed after the absorption of heat, what is the ratio v_2/v_1 ?

(A) $\frac{1}{2}$
(B) 1
(C) $\sqrt{2}$
(D) 2
(E) 4

63. Two people of unequal mass are initially standing still on ice with negligible friction. They then simultaneously push each other horizontally. Afterward, which of the following is true?

(A) The kinetic energies of the two people are equal.
(B) The speeds of the two people are equal.
(C) The momenta of the two people are of equal magnitude.
(D) The center of mass of the two-person system moves in the direction of the less massive person.
(E) The less massive person has a smaller initial acceleration than the more massive person.

64. Two parallel conducting plates, separated by a distance d, are connected to a battery of emf $\mathcal{E}$. Which of the following is correct if the plate separation is doubled while the battery remains connected?

(A) The electric charge on the plates is doubled.
(B) The electric charge on the plates is halved.
(C) The potential difference between the plates is doubled.
(D) The potential difference between the plates is halved.
(E) The capacitance is unchanged.

GO ON TO THE NEXT PAGE

Questions 65-66

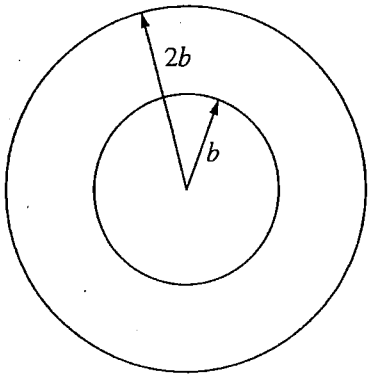

Two concentric circular loops of radii b and $2b$, made of the same type of wire, lie in the plane of the page, as shown above.

65. The total resistance of the wire loop of radius b is R. What is the resistance of the wire loop of radius $2b$?

(A) $R/4$
(B) $R/2$
(C) R
(D) $2R$
(E) $4R$

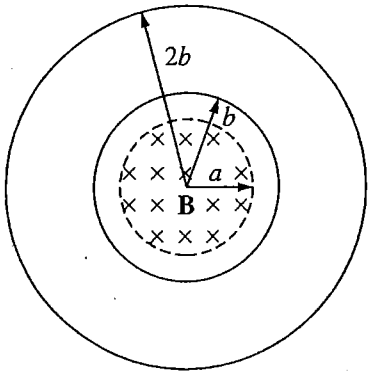

66. A uniform magnetic field **B** that is perpendicular to the plane of the page now passes through the loops, as shown above. The field is confined to a region of radius a, where $a < b$, and is changing at a constant rate. The induced emf in the wire loop of radius b is $\mathcal{E}$. What is the induced emf in the wire loop of radius $2b$?

(A) Zero
(B) $\mathcal{E}/2$
(C) $\mathcal{E}$
(D) $2\mathcal{E}$
(E) $4\mathcal{E}$

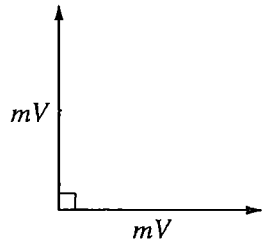

67. A stationary object explodes, breaking into three pieces of masses m, m, and $3m$. The two pieces of mass m move off at right angles to each other with the same magnitude of momentum mV, as shown in the diagram above. What are the magnitude and direction of the velocity of the piece having mass $3m$?

	Magnitude	Direction
(A)	$\frac{V}{\sqrt{3}}$	↗
(B)	$\frac{V}{\sqrt{3}}$	↙
(C)	$\frac{\sqrt{2}\,V}{3}$	↗
(D)	$\frac{\sqrt{2}\,V}{3}$	↙
(E)	$\sqrt{2}\,V$	↙

GO ON TO THE NEXT PAGE

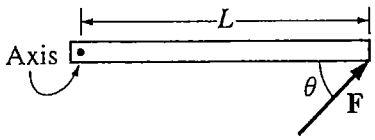

View from Above

68. A rod on a horizontal tabletop is pivoted at one end and is free to rotate without friction about a vertical axis, as shown above. A force **F** is applied at the other end, at an angle θ to the rod. If **F** were to be applied perpendicular to the rod, at what distance from the axis should it be applied in order to produce the same torque?

(A) $L \sin \theta$
(B) $L \cos \theta$
(C) L
(D) $L \tan \theta$
(E) $\sqrt{2}\, L$

69. Which of the following imposes a limit on the number of electrons in an energy state of an atom?

(A) The Heisenberg uncertainty principle
(B) The Pauli exclusion principle
(C) The Bohr model of the hydrogen atom
(D) The theory of relativity
(E) The law of conservation of energy

70. A 4 μF capacitor is charged to a potential difference of 100 V. The electrical energy stored in the capacitor is

(A) 2×10^{-10} J
(B) 2×10^{-8} J
(C) 2×10^{-6} J
(D) 2×10^{-4} J
(E) 2×10^{-2} J

STOP

END OF SECTION I

IF YOU FINISH BEFORE TIME IS CALLED, YOU MAY CHECK YOUR WORK ON THIS SECTION.

DO NOT GO ON TO SECTION II UNTIL YOU ARE TOLD TO DO SO.